Who Has the Most Money?

Amazing Fact

If the world was a village of 100 people, the richest person would have more money than everyone else put together.

Challenge

Add the coins in each purse together.

a.

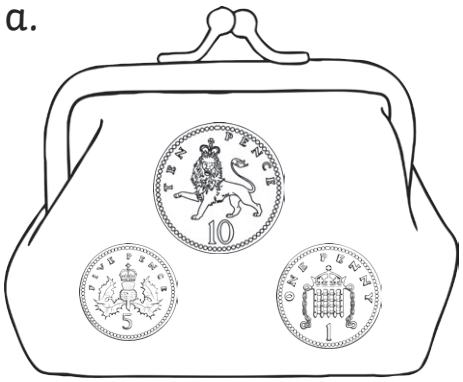

b.

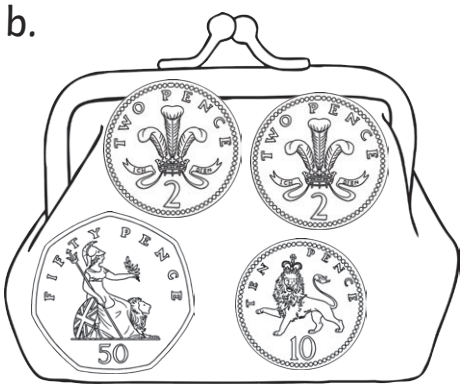

c.

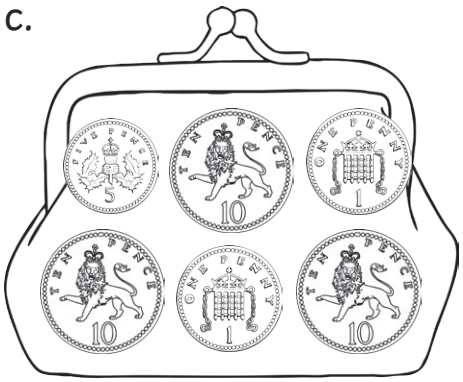

d.

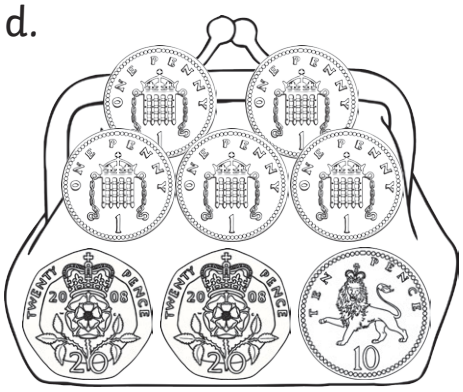

e.

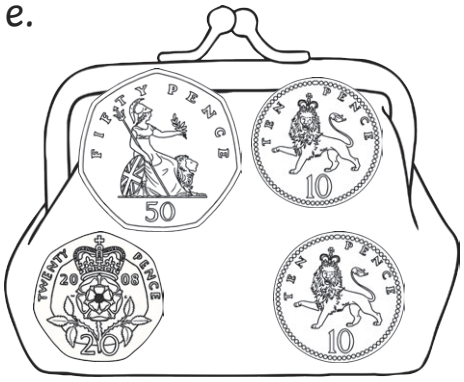

f.

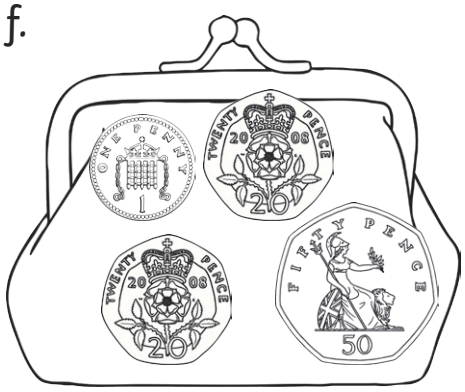

Now, order the purses from the the smallest to the greatest in the boxes.

☐ ☐ ☐ ☐ ☐ ☐

You could also try to find out:

- who the richest person in the world is;
- which country has the most billionaires;
- which are the poorest countries.

Who Has the Most Money? **Answers**

a.

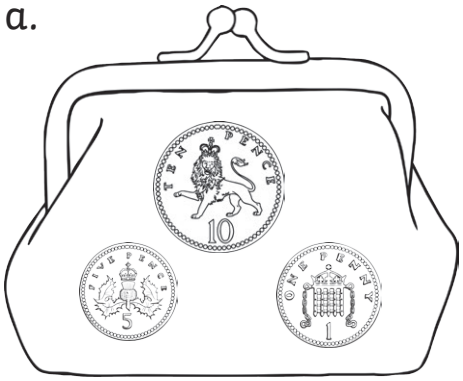

16p

b.

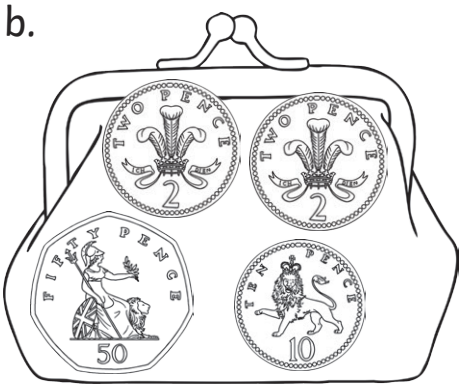

64p

c.

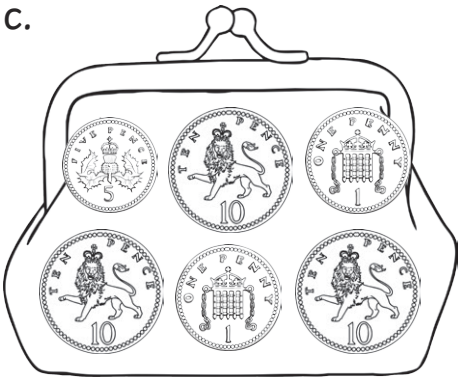

37p

d.

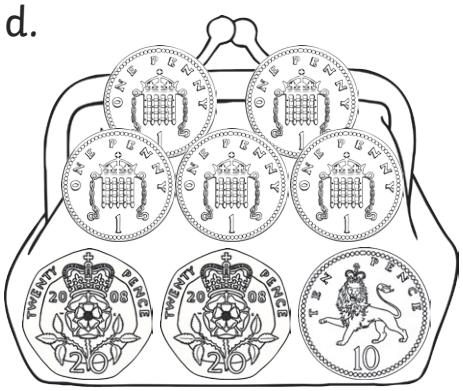

55p

e.

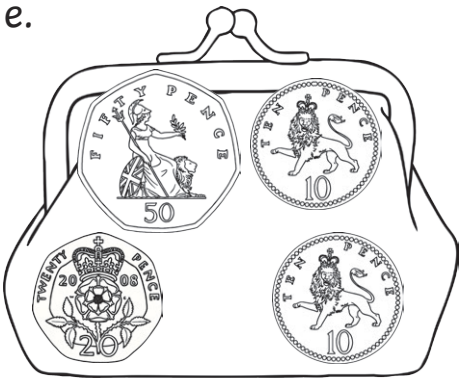

90p

f.

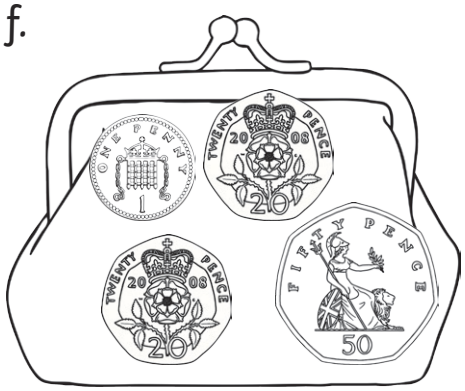

91p

Now, order the purses from the the smallest to the greatest in the boxes.

a	**c**	**d**	**b**	**e**	**f**