Look at the groups of 2s. Write the 2 times tables multiplication fact for them.

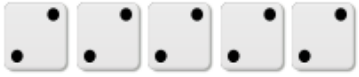	5 x 2 = 10
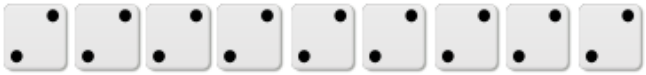	
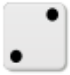	
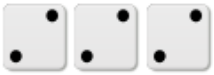	
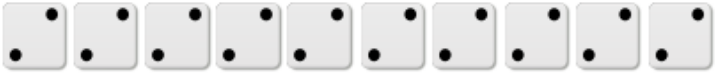	
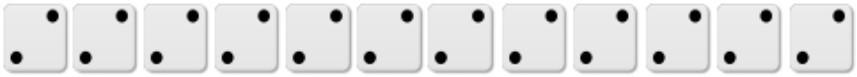	
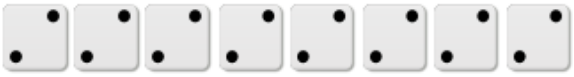	
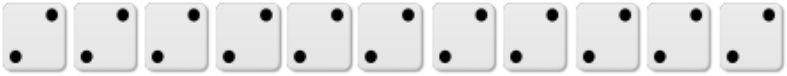	

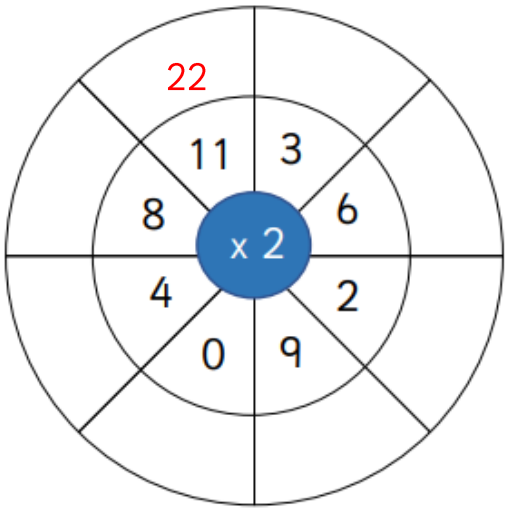

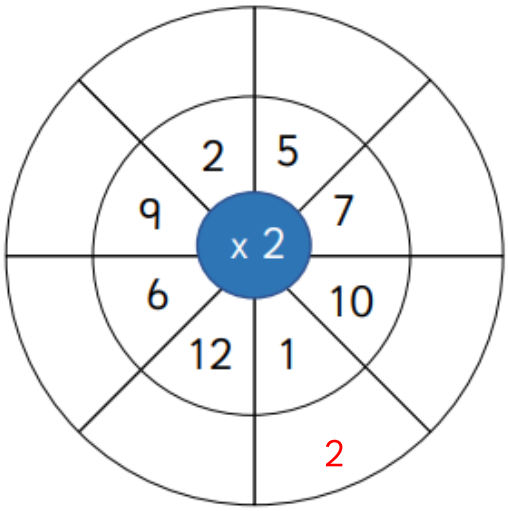

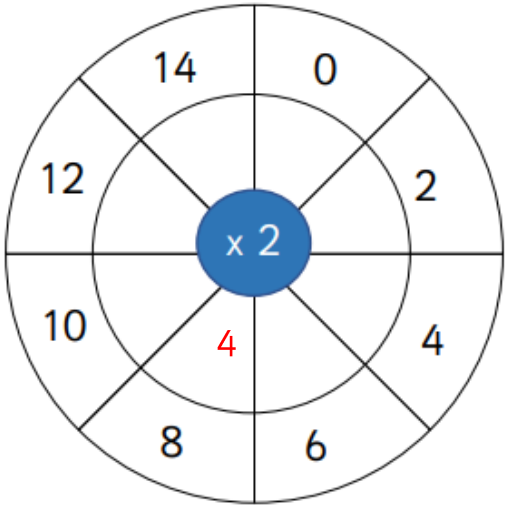

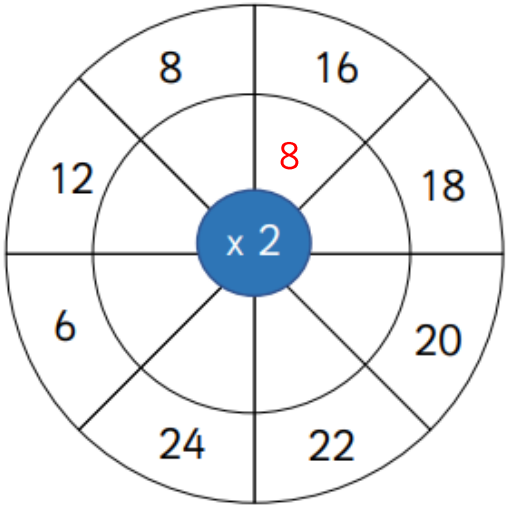

Can you fill in these multiplication wheels? Some answers have been done for you in red.