1

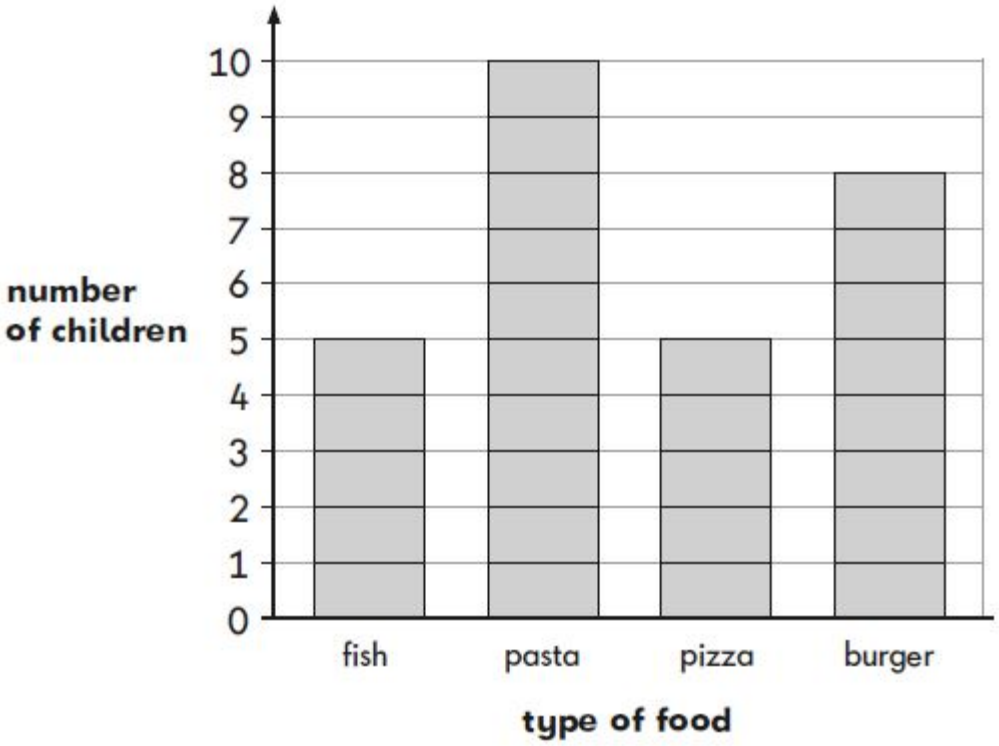

This chart shows what class 2 ate for lunch today.

Fewer children ate pizza than burger.

How many fewer?

children

2

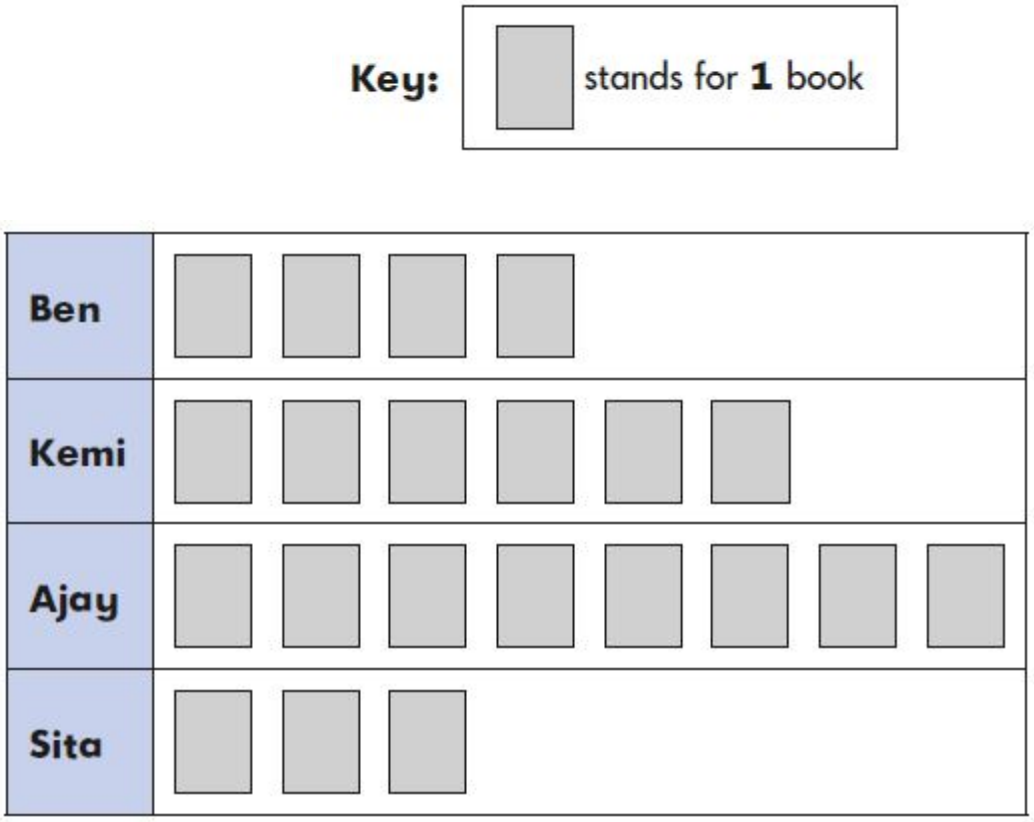

Some children make a chart of

how many books they read in a week.

Which children read **fewer than 5** books?

Circle them.

Ben **Kemi**

Ajay **Sita**

3

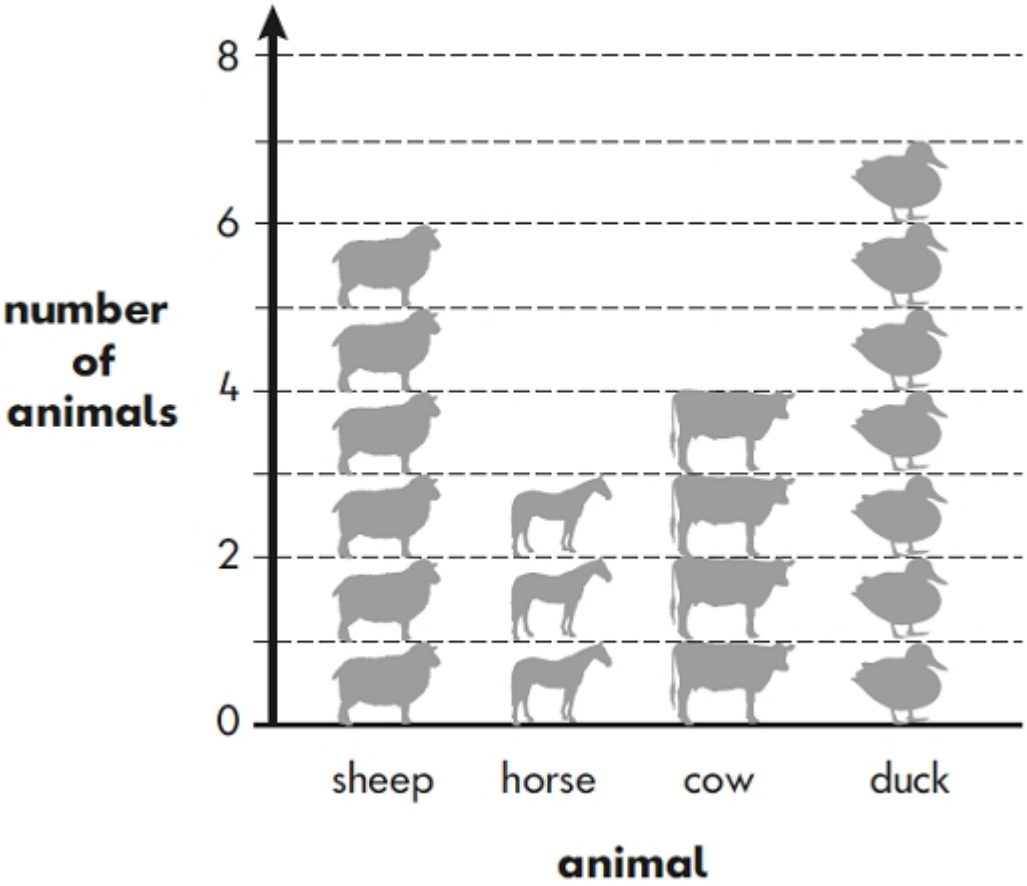

This diagram shows the number of animals at a farm.

(a) How many sheep and cows are there altogether?

(animals)

(b) There are more ducks than horses. How many more?

4

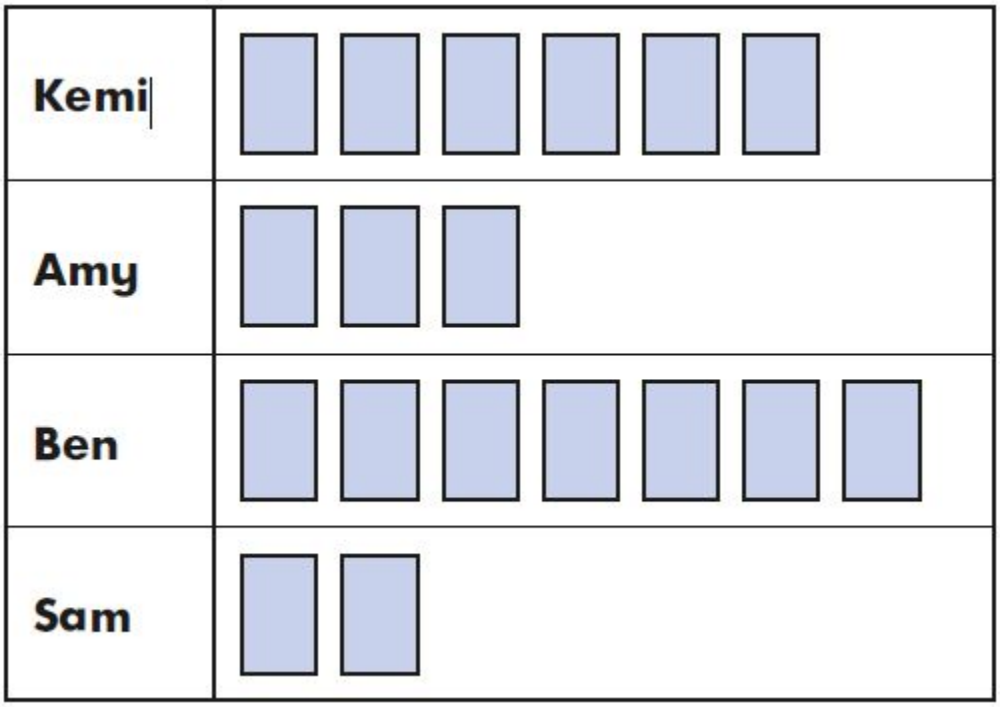

The chart shows the number of stickers four children have.

Kemi has more stickers than Sam.

How many **more**?

5

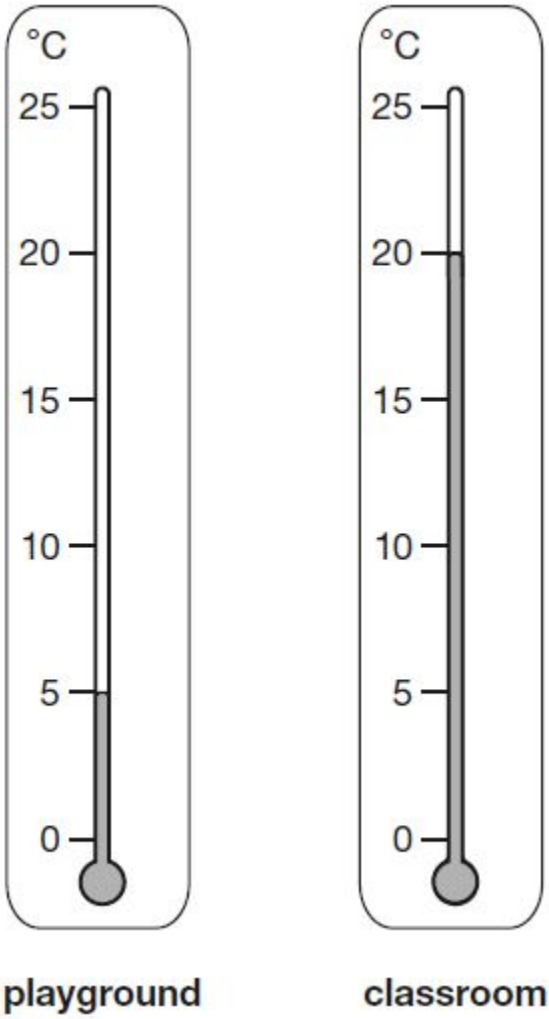

Look at the thermometers.

The temperature on the playground is lower than the temperature in the classroom.

How much lower?

°C