Who Has the Most Money?

Amazing Fact

If the world was a village of 100 people, the richest person would have more money than everyone else put together.

Challenge

Add the money in each purse together.

a.

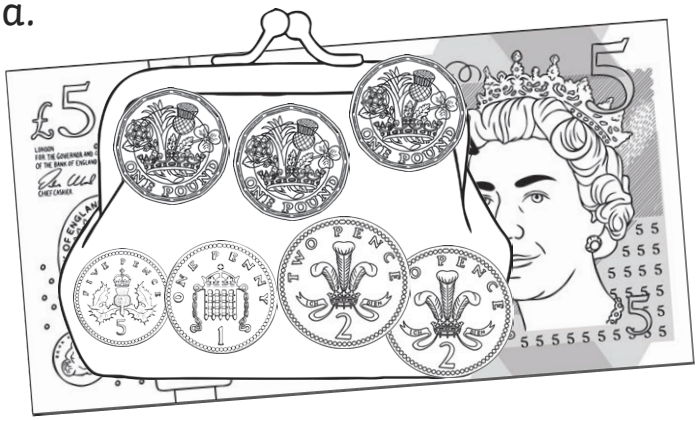

_____

b.

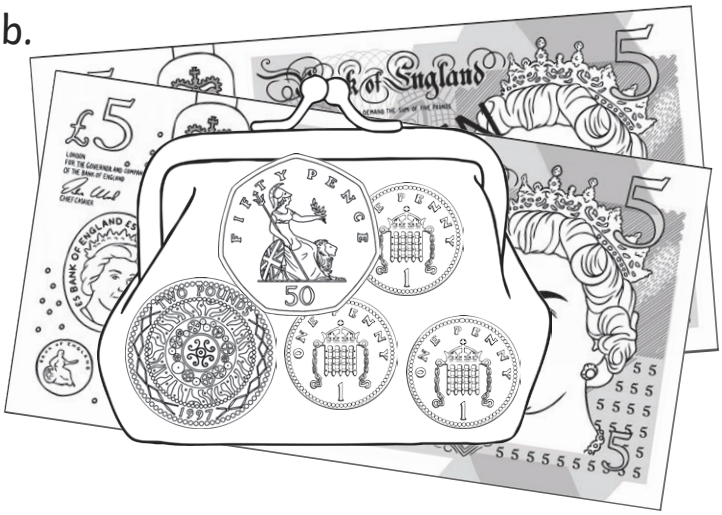

_____

c.

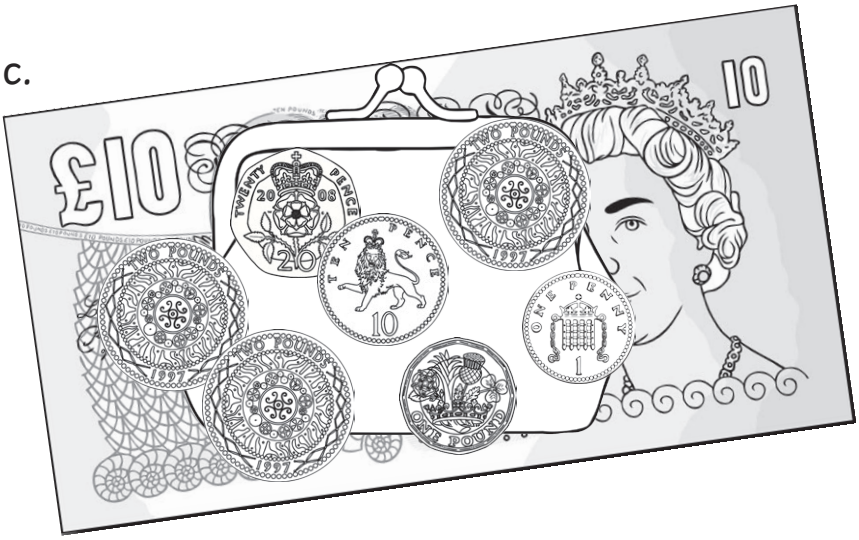

_____

d.

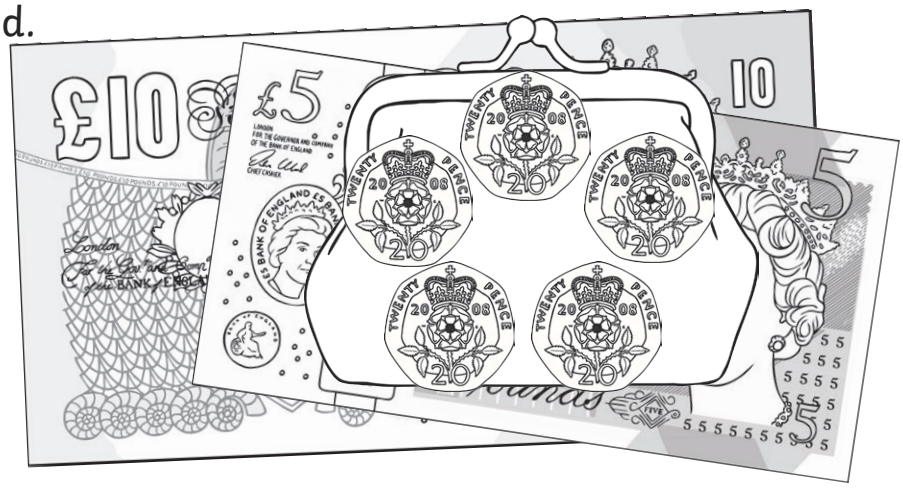

e.

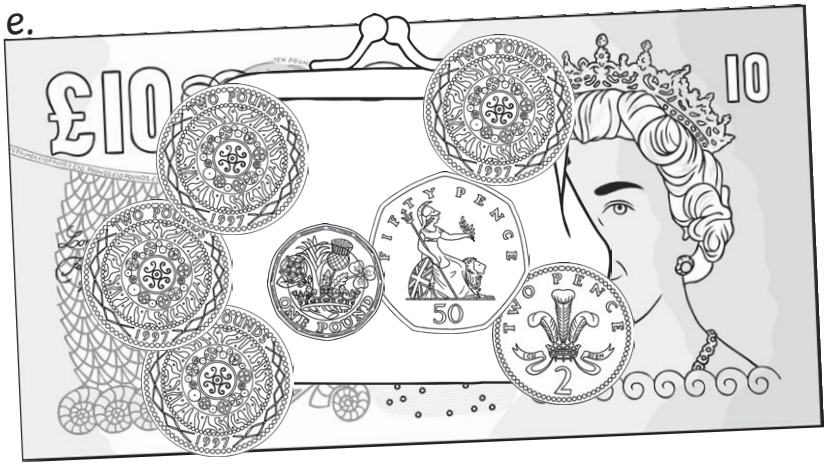

f.

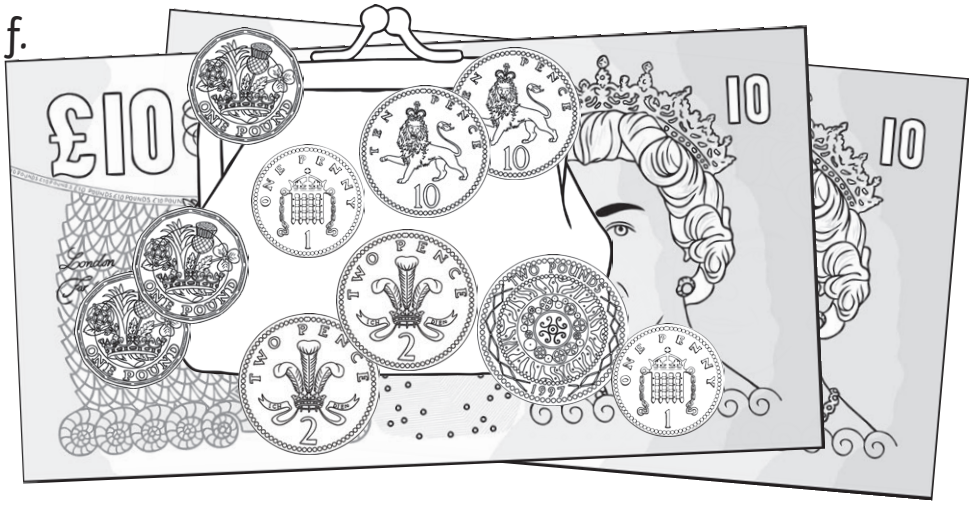

Now, order the purses from the the smallest to the greatest in the boxes.

☐ ☐ ☐ ☐ ☐ ☐

You could also try to find out:

- who the richest person in the world is;
- which country has the most billionaires;
- which are the poorest countries.

Who Has the Most Money? **Answers**

a.

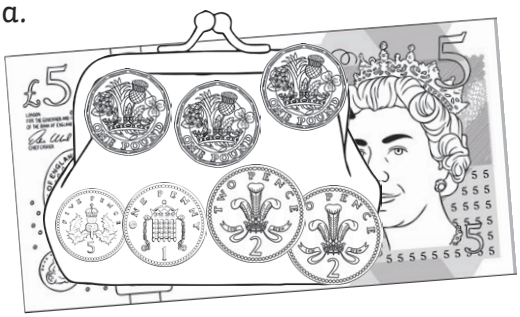

£8.10

d.

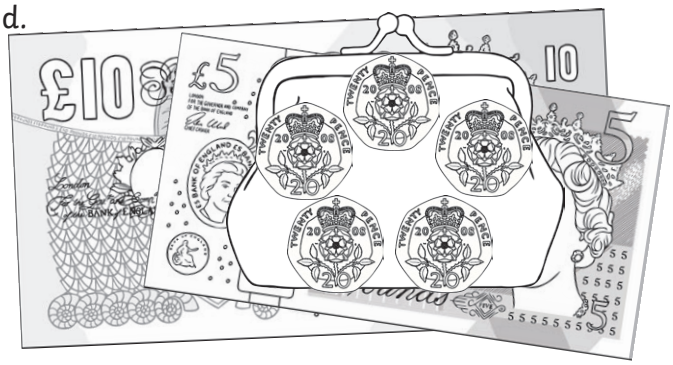

£16.00

b.

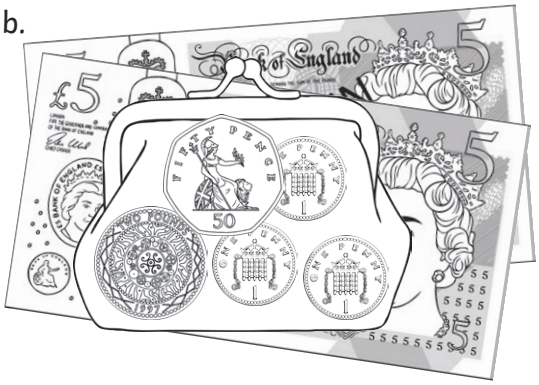

£12.53

e.

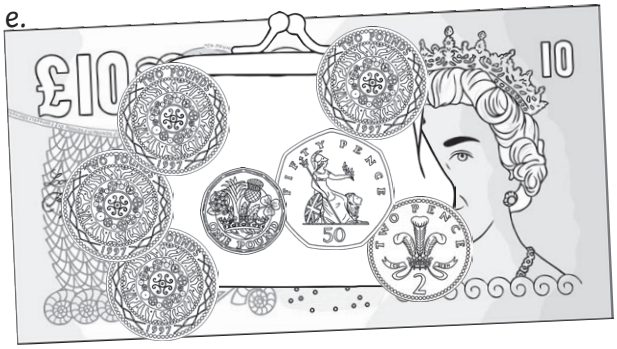

£19.52

c.

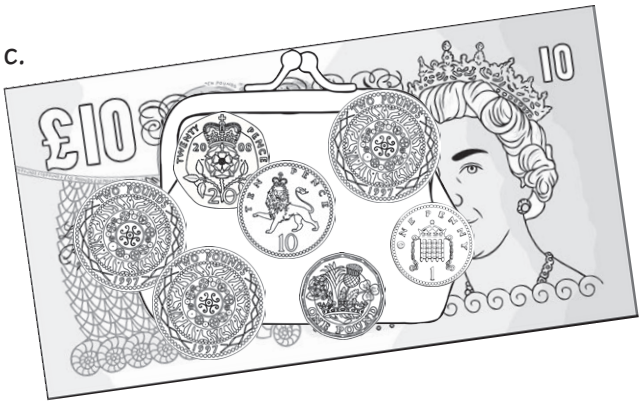

£17.31

f.

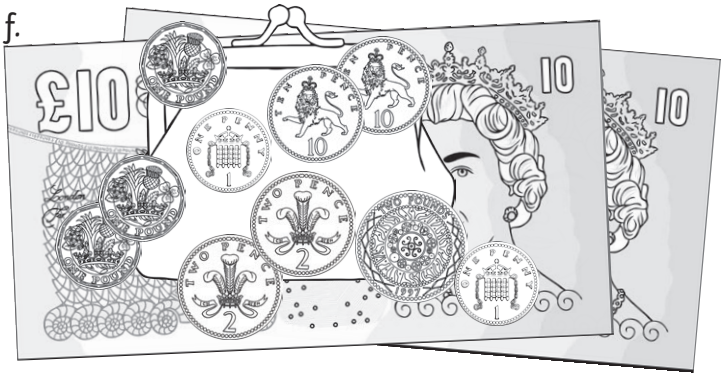

£25.26

Now, order the purses from the the smallest to the greatest in the boxes.

a	**b**	**d**	**c**	**f**	**e**