Drawing 2D Shapes

I can draw and name common 2D shapes.

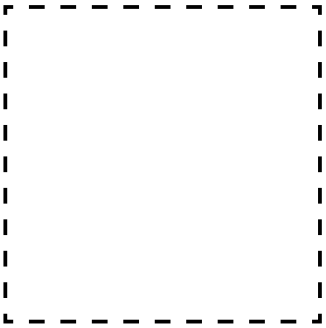

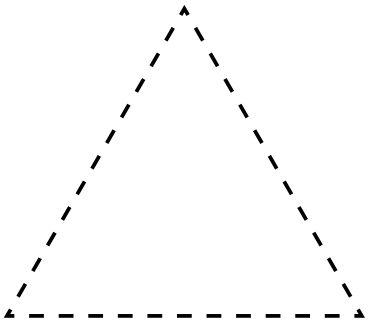

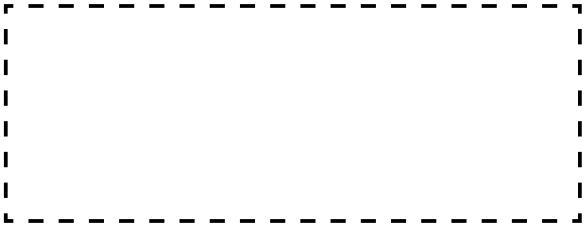

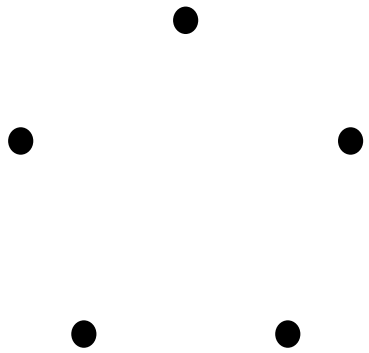

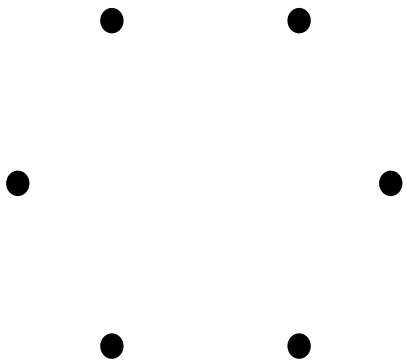

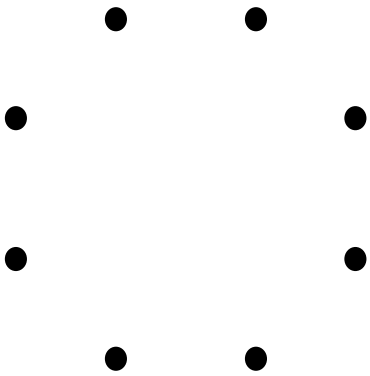

Can you draw and name these 2D shapes?

Word Bank

square	rectangle	triangle	pentagon	hexagon	octagon

Drawing 2D Shapes

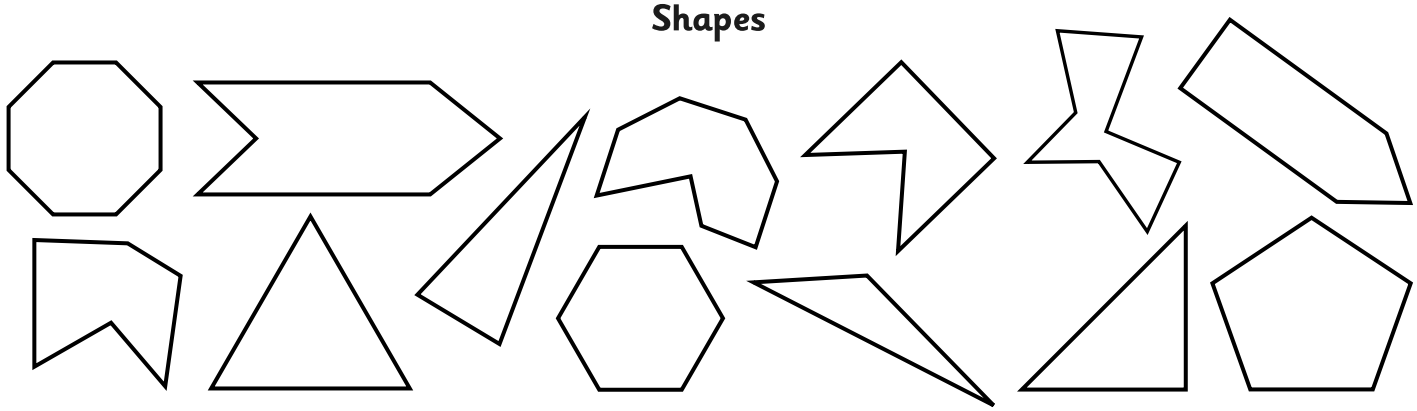

I can draw and name common 2D shapes.

Can you draw the shapes in the correct boxes?

Can you write the name of the shape underneath your drawing?

Triangles	Pentagons
Hexagons	**Octagons**

Shapes

Drawing 2D Shapes

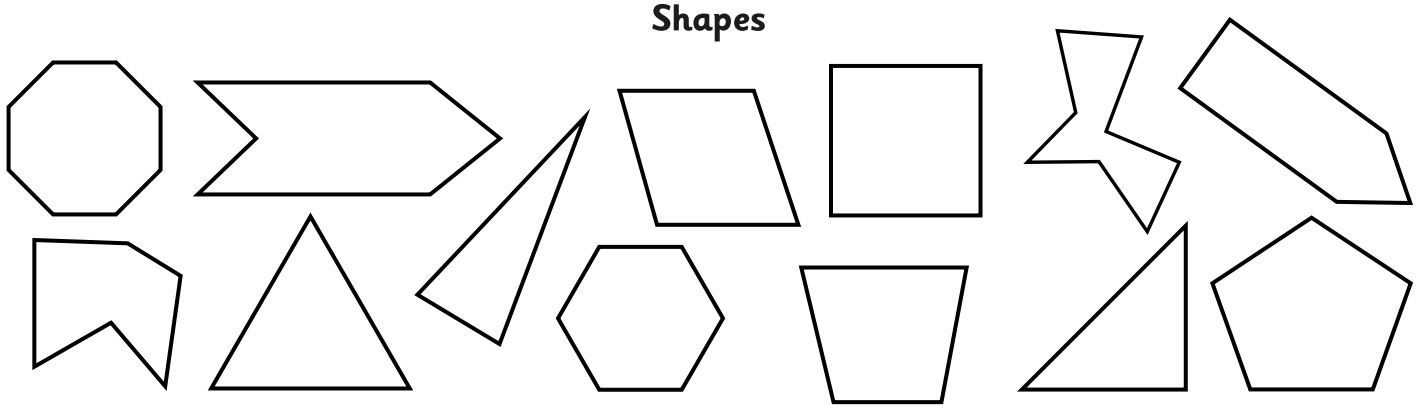

I can draw and name common 2D shapes.

Can you draw the shapes in the correct boxes?
Can you write the name of the shape underneath your drawing?

	Regular	Irregular
Pentagon		
Not a pentagon		

Shapes

Drawing 2D Shapes Answers

Can you draw and name these 2D shapes?

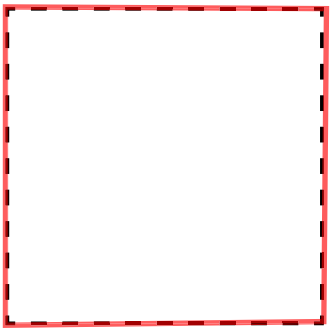

Square

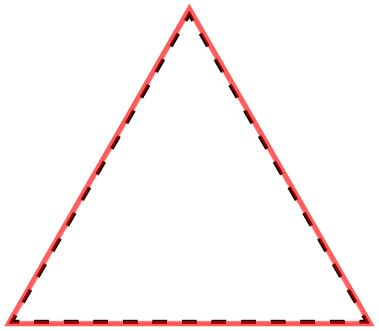

Triangle

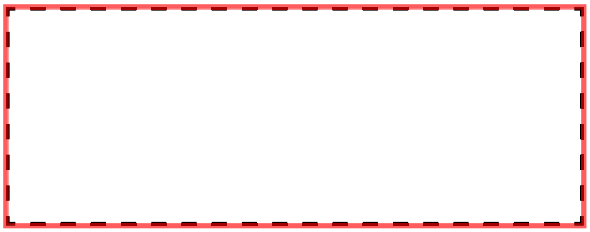

Rectangle

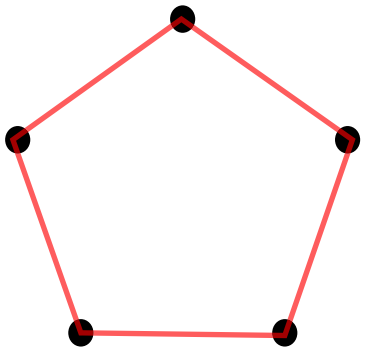

Pentagon

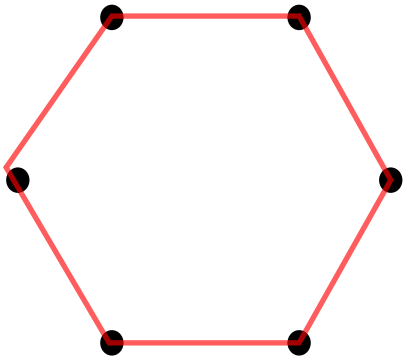

Hexagon

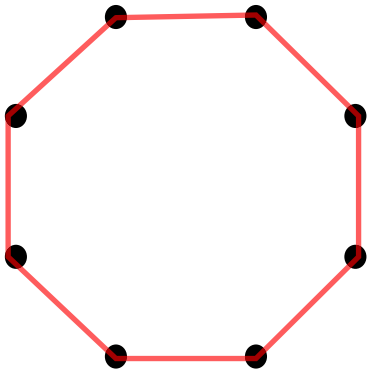

Octagon

Word Bank

square	rectangle	triangle	pentagon	hexagon	octagon

Drawing 2D Shapes Answers

Can you draw the shapes in the correct boxes?
Can you write the name of the shape underneath your drawing?

Triangles

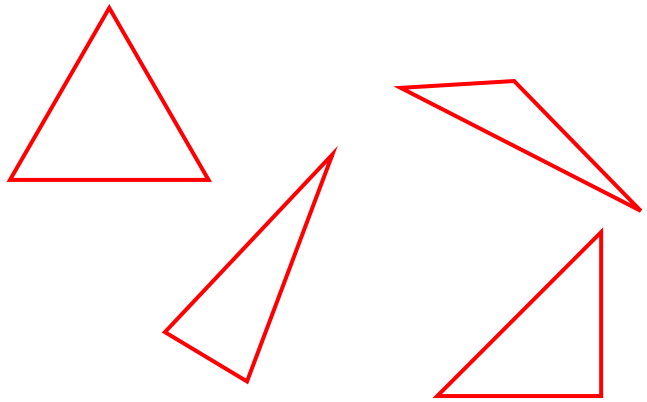

Pentagons

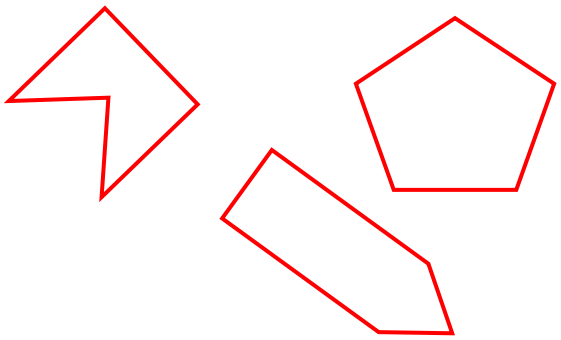

Hexagons

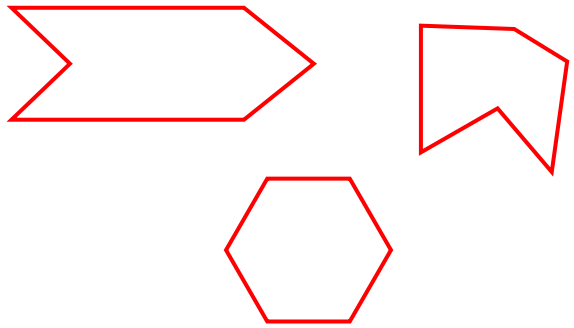

Octagons

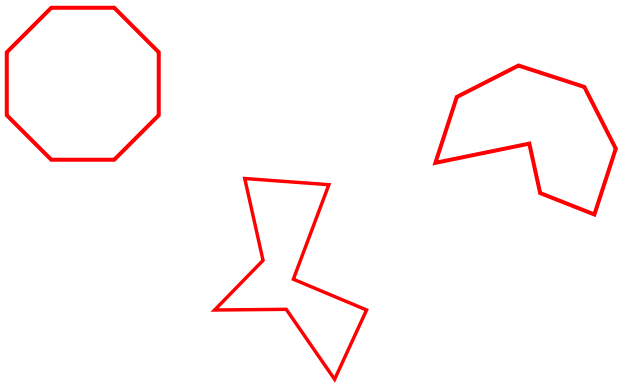

Shapes

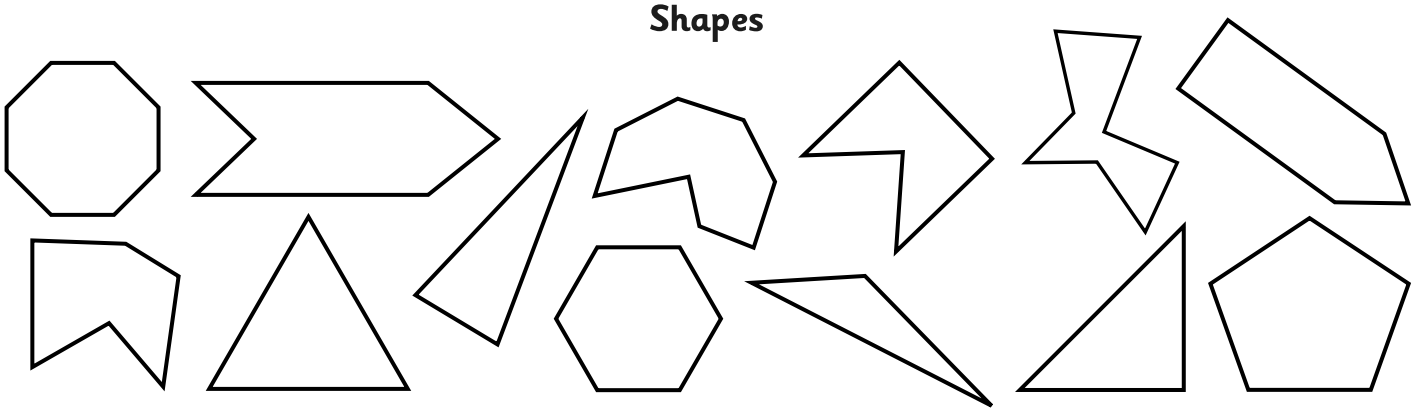

Drawing 2D Shapes Answers

Can you draw the shapes in the correct boxes?
Can you write the name of the shape underneath your drawing?

	Regular	Irregular
Pentagon	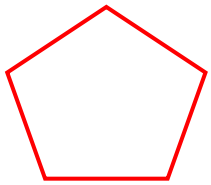	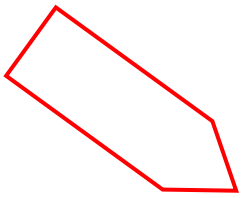
Not a pentagon	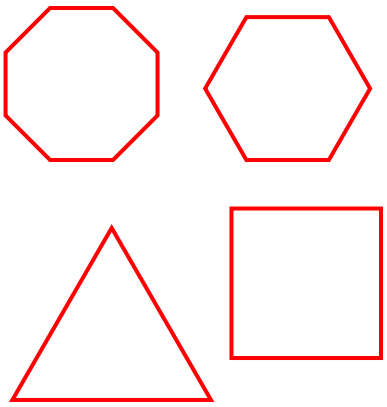	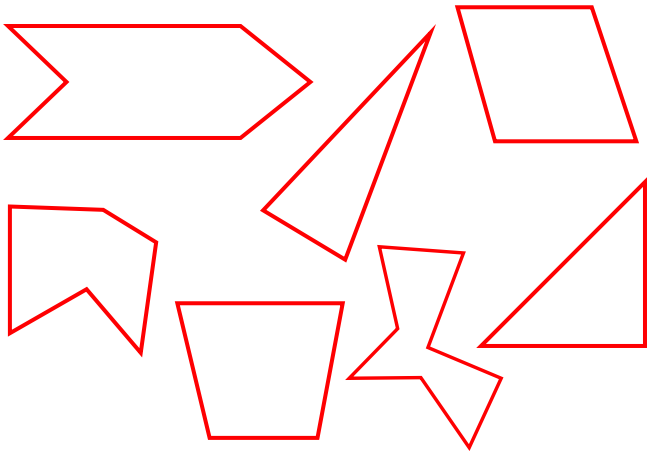

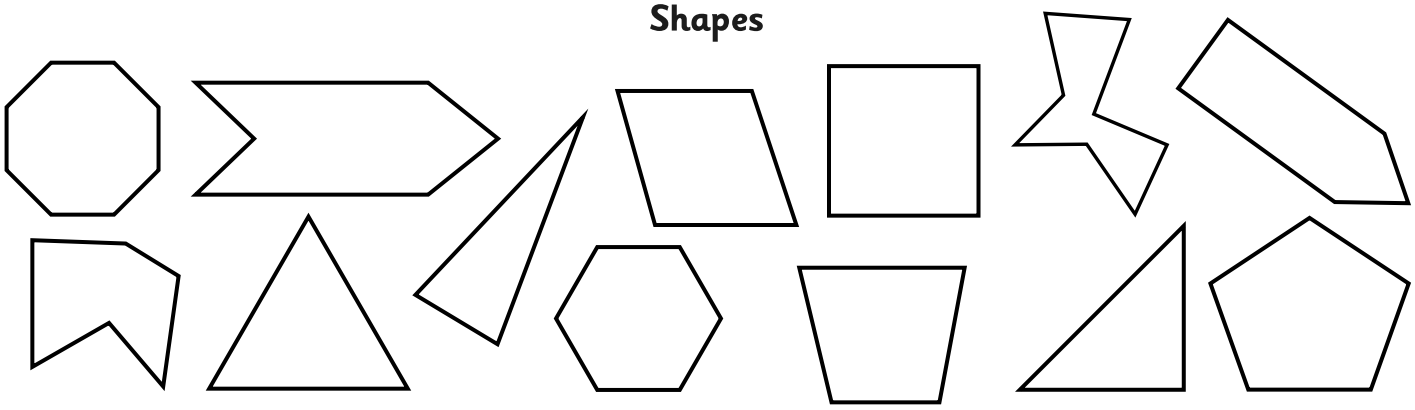

Shapes