1

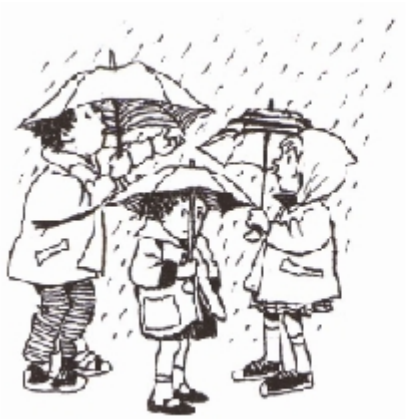

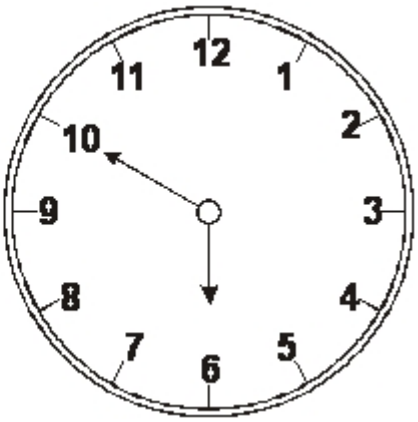

It started raining at this time.

It rained for one hour.

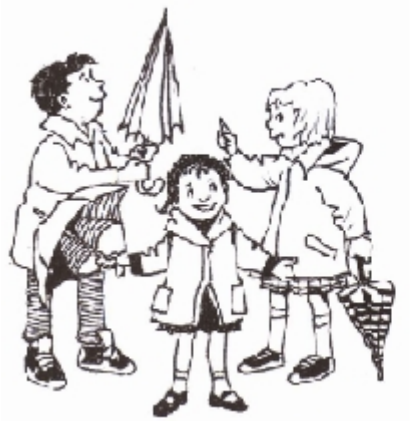

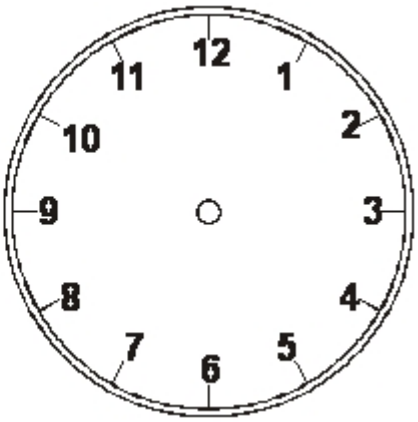

Show the time on the clock when it stopped raining.

2

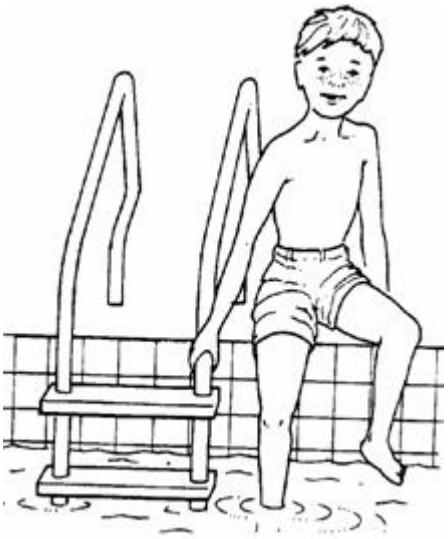

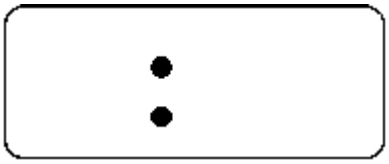

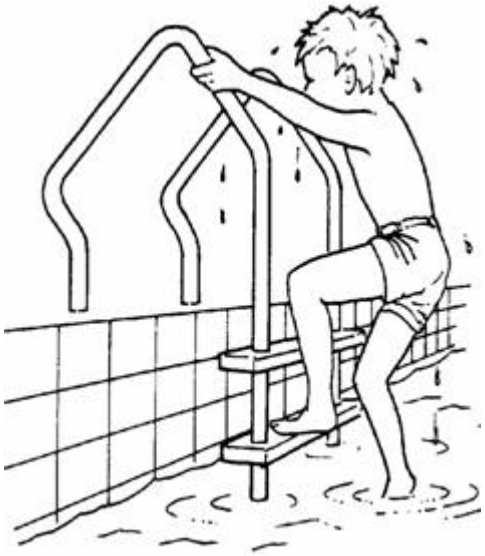

Mark got into the pool at 3.30 pm.

3:30

He was in the pool for 40 minutes.

At what time did he get out?

3

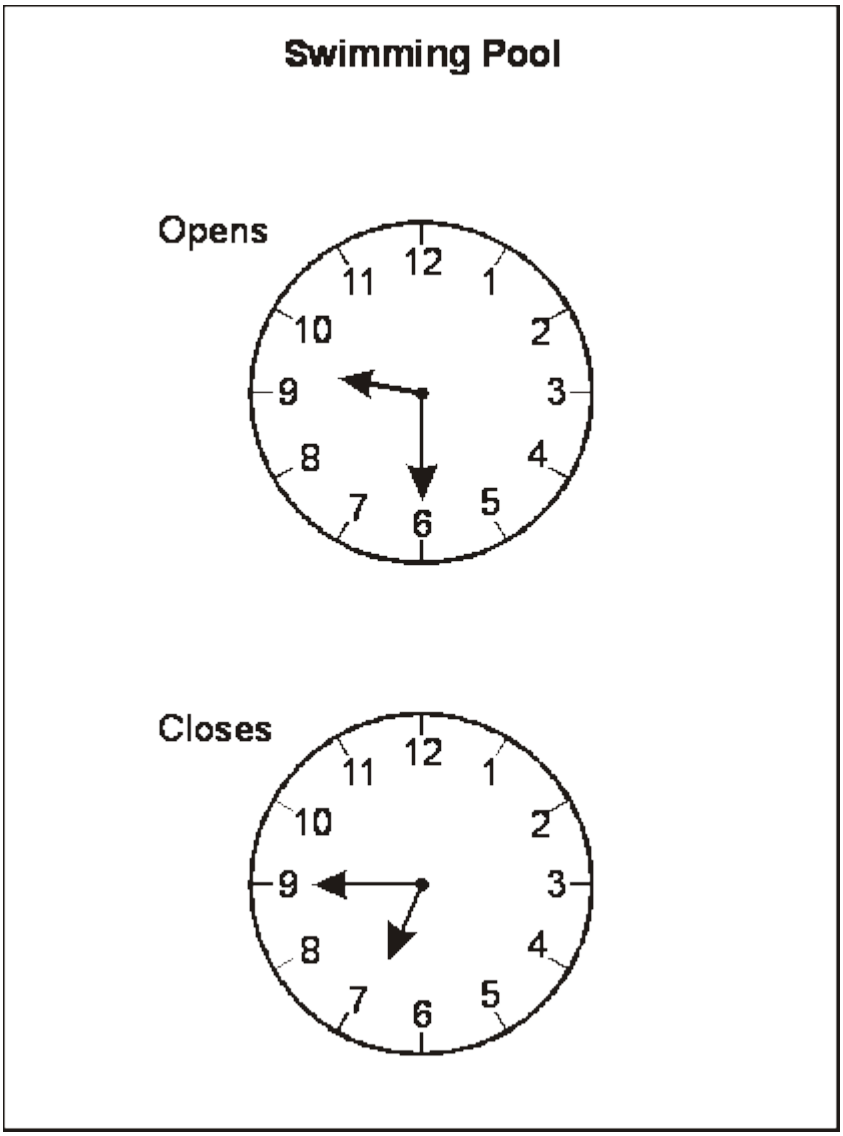

At what time does the pool open?

4

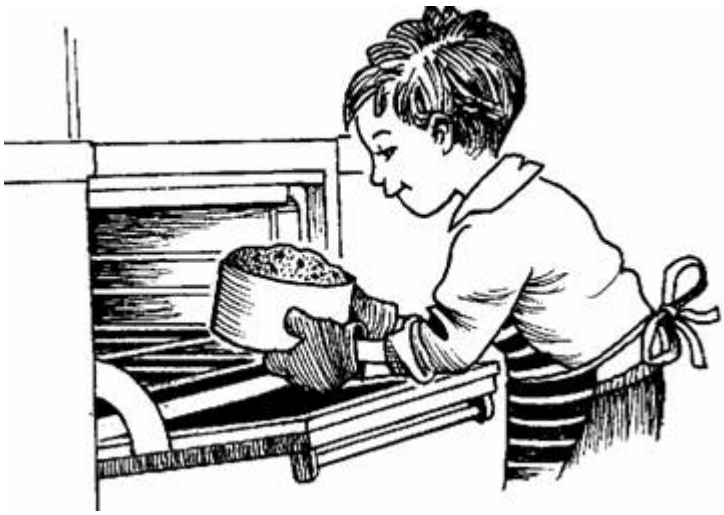

The cake started to cook at this time.

09:25

It cooked for **50** minutes.

At what time did it finish cooking?

:

5 This table shows the ages of some children.

Name	Age	
Fred	7 years	4 months
Harriet	7 years	0 months
Isla	6 years	10 months
Julian	7 years	6 months
Kate	6 years	11 months
Asim	6 years	11 months

Who is the youngest?

6

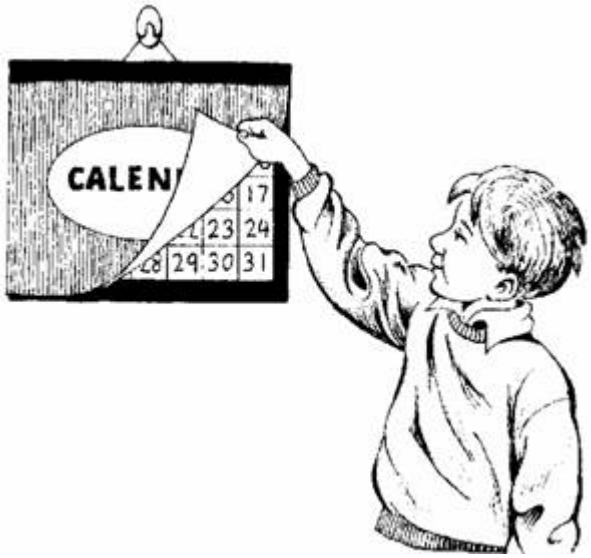

A week has **7** days.

How many weeks are there in **35** days?

weeks

7

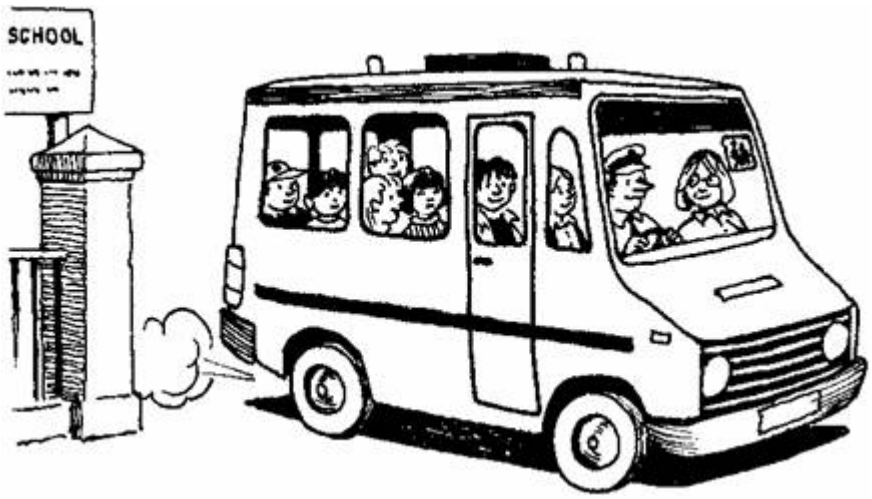

The bus left at 9 o'clock to go to the zoo.

It arrived 1 hour and 15 minutes later.

Draw a ring around the time it got to the zoo.

9:15 11:15 9:30

10:45 10:15

8 This table shows the ages of some children.

Name	Age	
Fred	7 years	4 months
Harriet	7 years	0 months
Isla	6 years	10 months
Julian	7 years	6 months
Kate	6 years	11 months
Asim	6 years	11 months

How many children are older than Harriet?

children

9

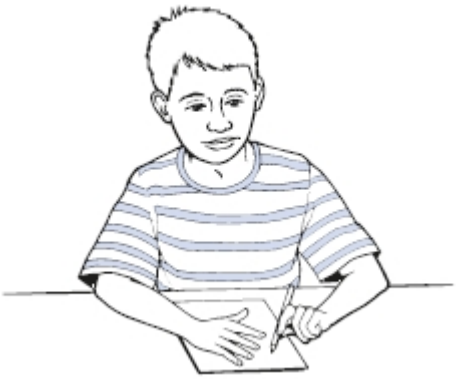

Harry does English and maths homework each week.

It takes him a total of two and a half hours.

He spends **80** minutes doing English homework.

How many **minutes** does he spend doing maths homework?

minutes

10 Draw a tick (✓) on the clock which shows half past three

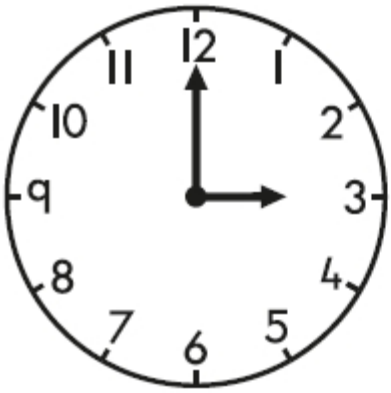

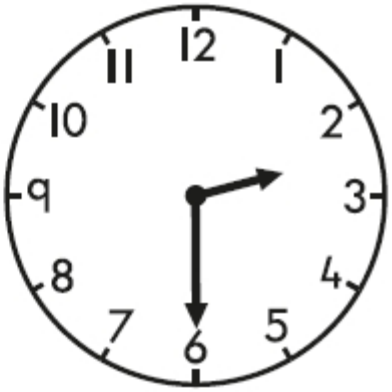

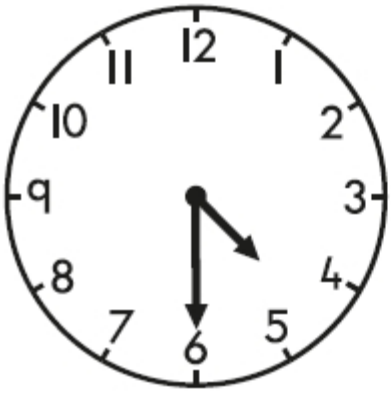

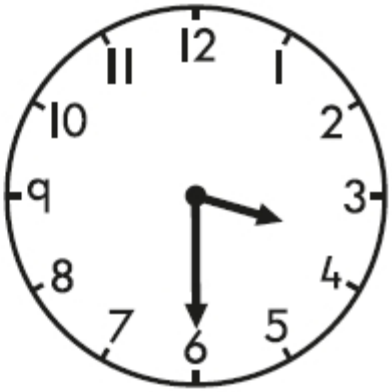

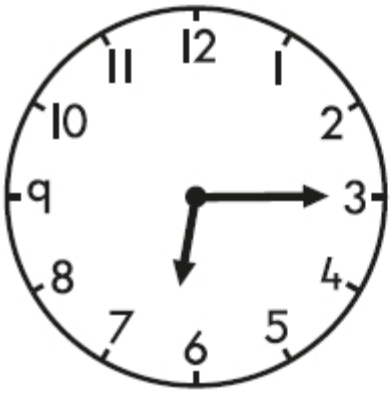

11 Harry leaves school at

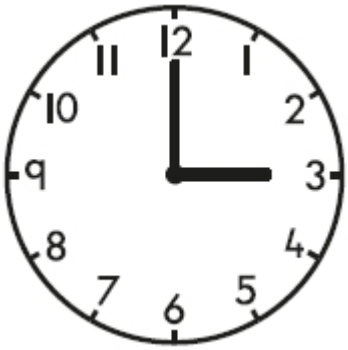

He gets home at

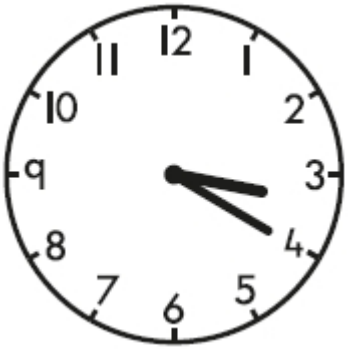

How long does he take to get home?

minutes

12

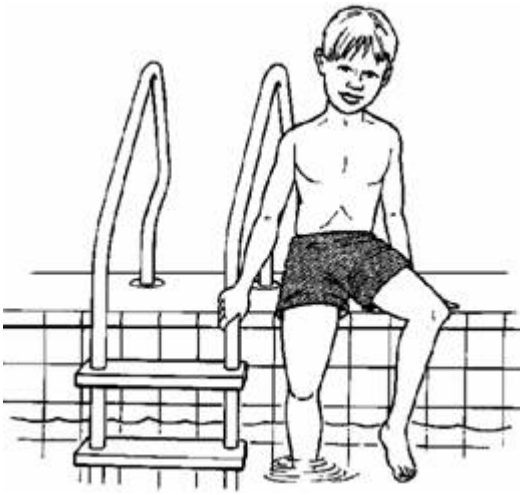

The table shows the times when some children start their swimming lessons.

name	time
Desi	9.15 am
Ella	9.45 am
Harry	8.45 am
Sita	7.15 am
Tom	8.15 am
Vicky	7.45 am

Which **2** children have lessons between Harry and Sita?

[ ] and [ ]

13 Match each clock to the time it shows.

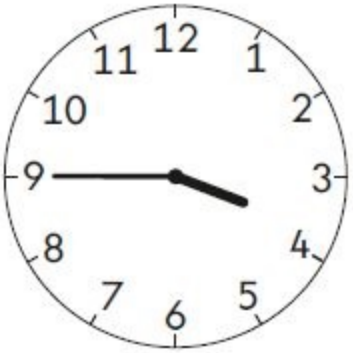

twenty-five past four

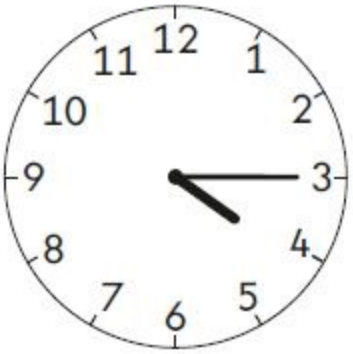

quarter to four

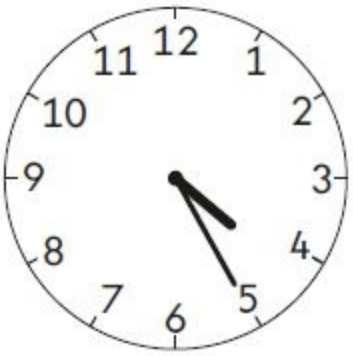

quarter past four

14

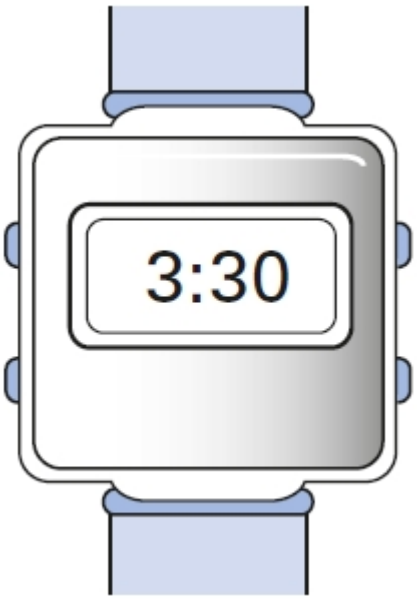

Sita's watch shows this time.

Harry's watch shows the same time.

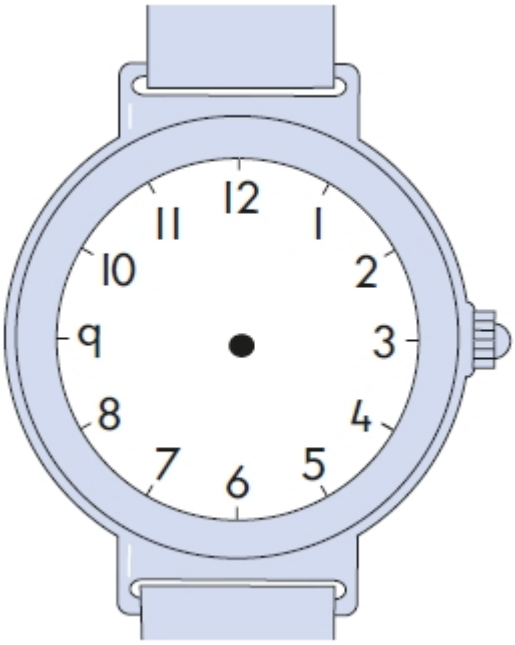

Draw the hands on his watch.

15

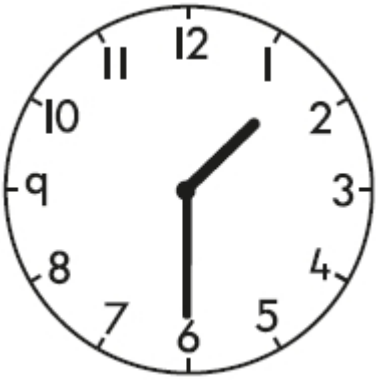

Look at this clock.

What time will the clock show **two hours later**?

Tick (✓) it.

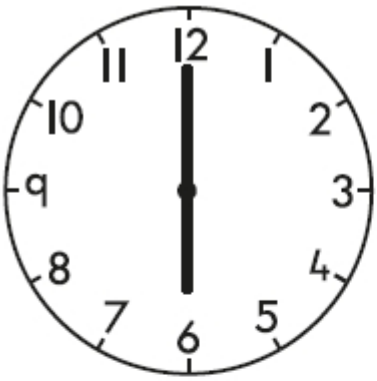

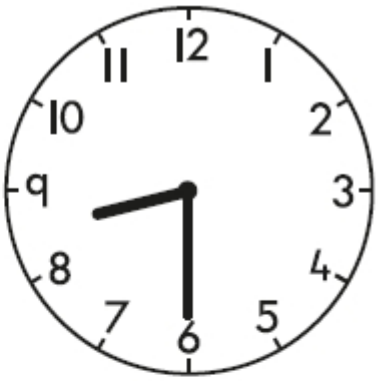

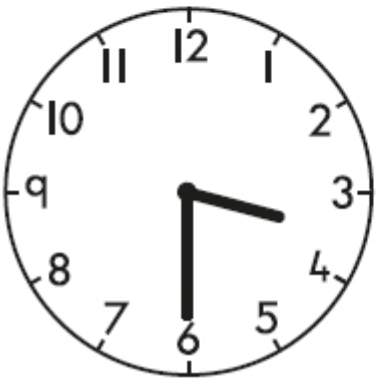

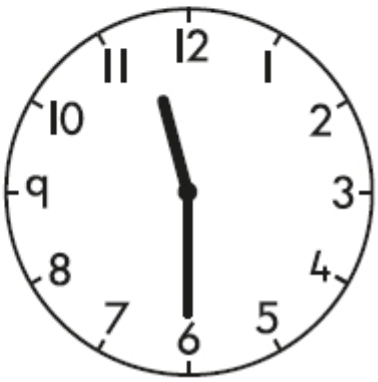

16

One clock shows a time between **3 o'clock** and **5 o'clock** in the same afternoon.

Tick (✓) it.

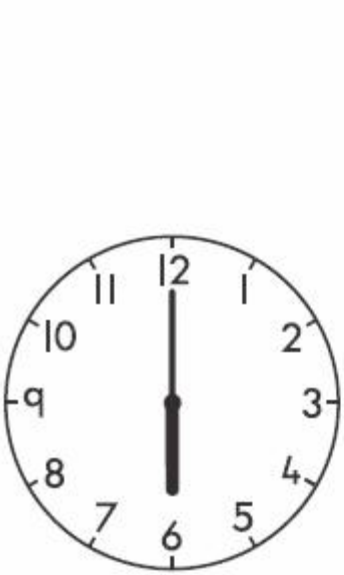

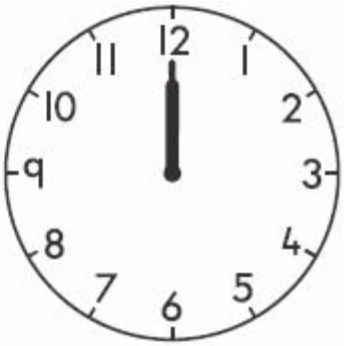

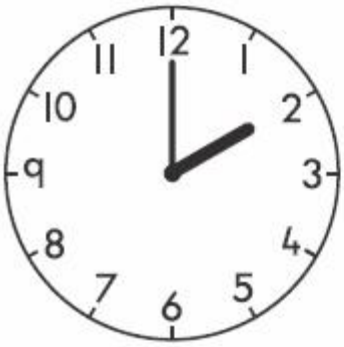

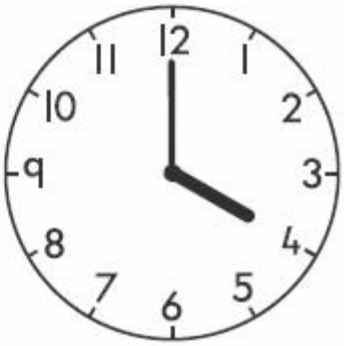

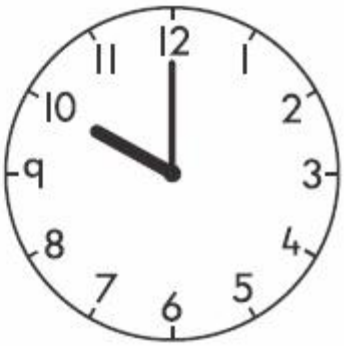

17

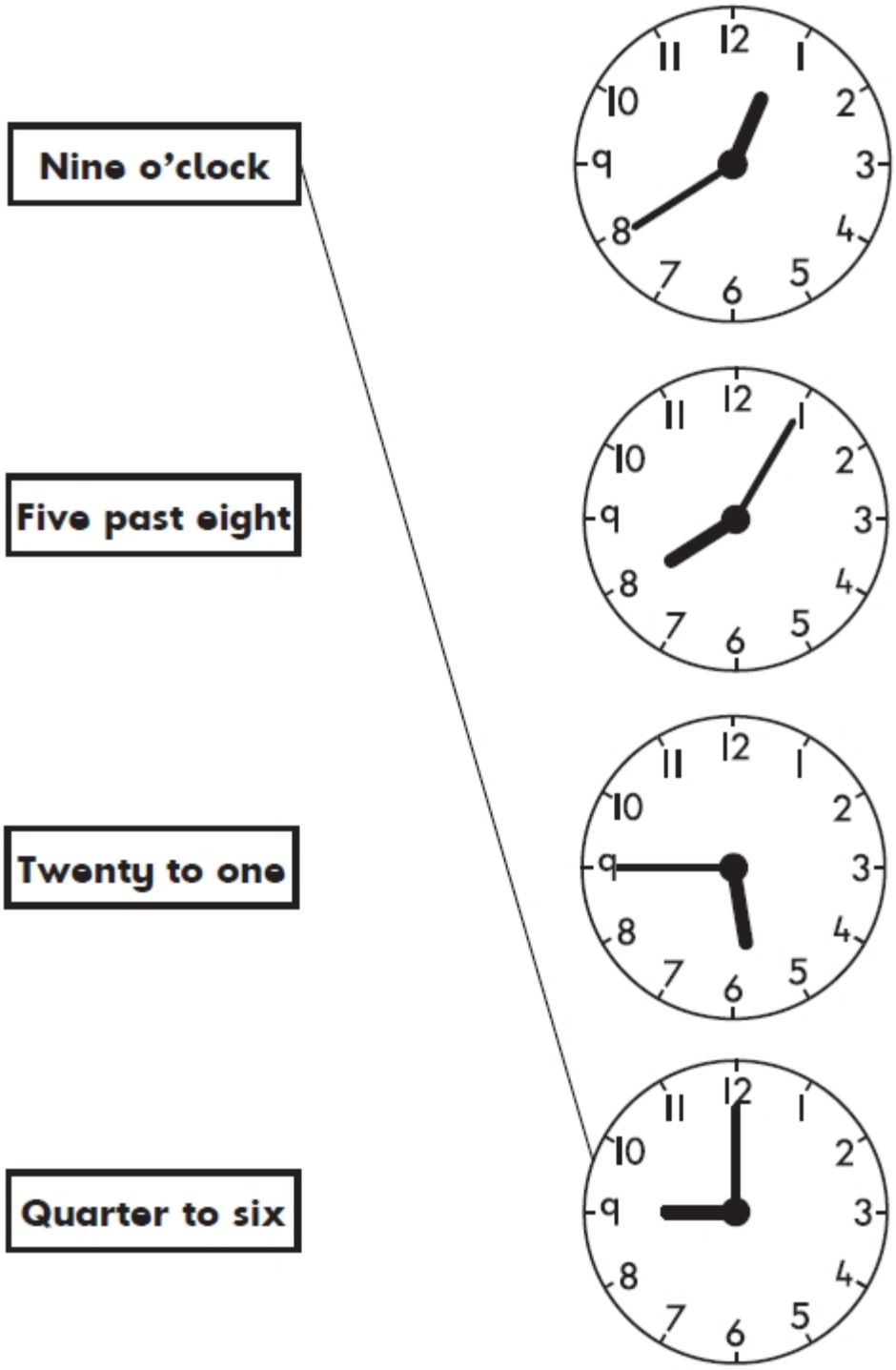

Draw lines to match the correct times to the clocks.

One has been done for you.

18

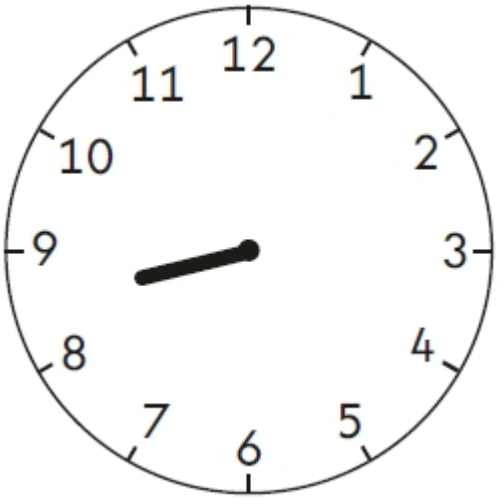

Draw the minute hand on the clock to show **twenty-five past eight**.

19 Kemi goes to four clubs each week.

Which club lasts the **longest**?

Circle it.

Swimming 45 minutes	**Art** 2 hours
Music 75 minutes	**Drama** 1 hour

20 Tick the clock face that shows **ten past twelve**.

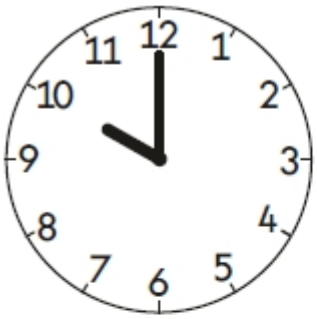

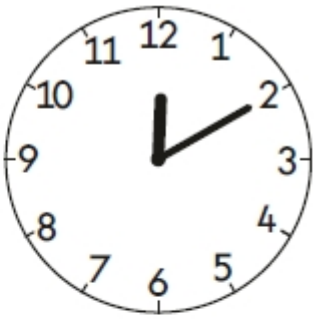

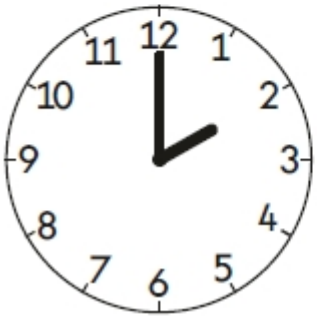

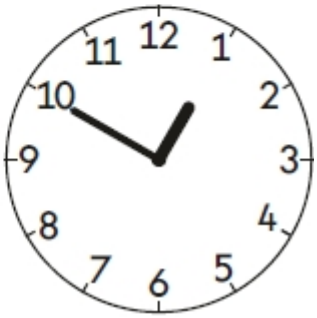

21

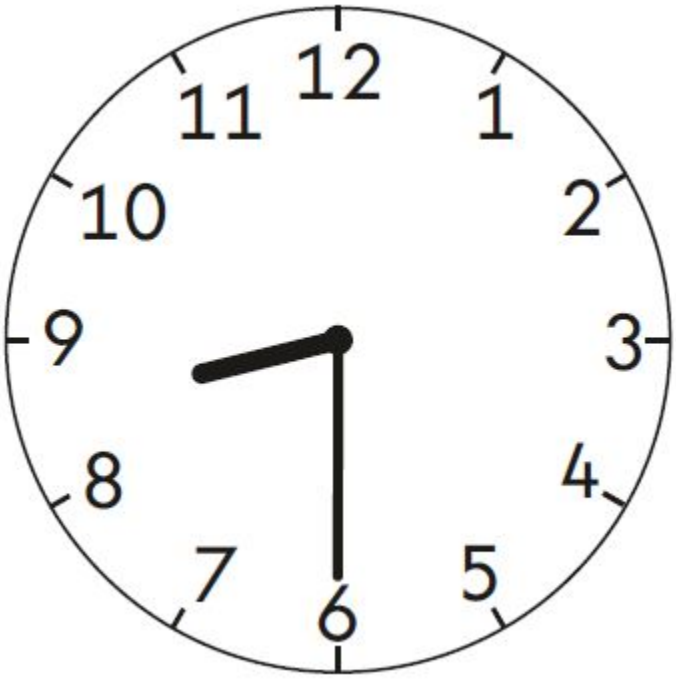

What time does the clock show?

Tick the correct box.

twenty to 6	half past 9
half past 8	quarter to 6

22

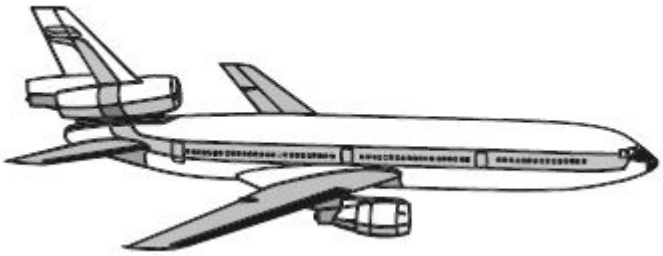

One plane lands every minute.

How many planes land in **1 hour**?

planes

23 Circle the **shortest** time.

73 minutes 10 minutes 45 minutes 1 hour