Name: _____ Primary 5-a-day Bronze

8th July

$4 \times 4 \times 2$

$6 \times 6 = 50 - \square$

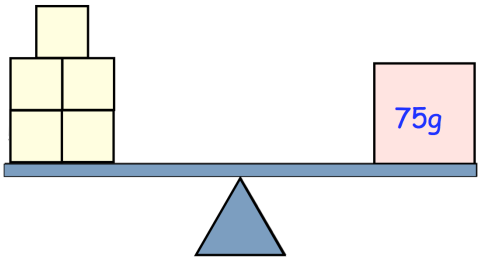

How much does one yellow block weigh?

Circle all the numbers that are multiples of six

10 16 24 28 32

Sidney has 40p Jessica has 52p

Jessica gives some money to Sidney. They now have the **same amount of money**.

How much money did Jessica give Sidney?

© Corbettmaths 2017